PARTS OF THE LIGHT MICROSCOPE

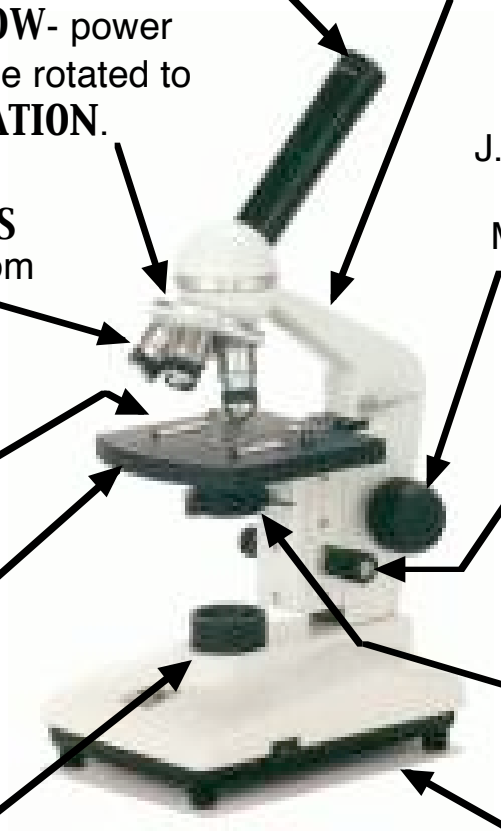

A. **EYEPIECE**
Contains the **OCULAR** lens

B. **NOSEPIECE**
Holds the **HIGH**- and **LOW**- power objective **LENSES**; can be rotated to change **MAGNIFICATION**.

C. **OBJECTIVE LENSES**
Magnification ranges from **10** X to **40** X

D. **STAGE CLIPS**
HOLD the slide in place

E. **STAGE**
Supports the **SLIDE** being viewed

F. **LIGHT SOURCE**
Projects light **UPWARDS** through the diaphragm, the **SPECIMEN**, and the **LENSES**

G. **BASE**
Supports the **MICROSCOPE**

H. **DIAPHRAGM**
Regulates the amount of **LIGHT** on the specimen

I. **FINE ADJUSTMENT KNOB**
Moves the stage slightly to **SHARPEN** the image

J. **COARSE ADJUSTMENT KNOB**
Moves the stage up and down for **FOCUSING**

K. **ARM**
Used to **SUPPORT** the microscope when carried

What happens as the power of magnification increases?

Power = 10 x 4 = 40

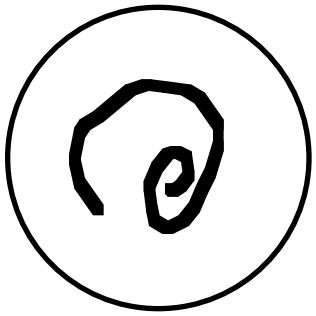

Power = 10 x 10 = 100

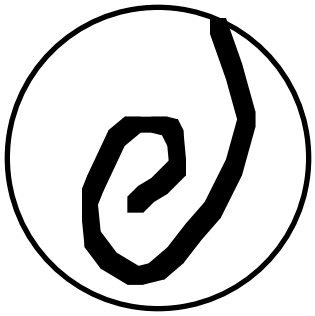

Power = 10 x 40 = 400

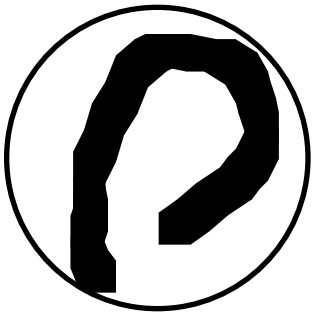

Microscope Mania

Name _____

Compound Light Microscope

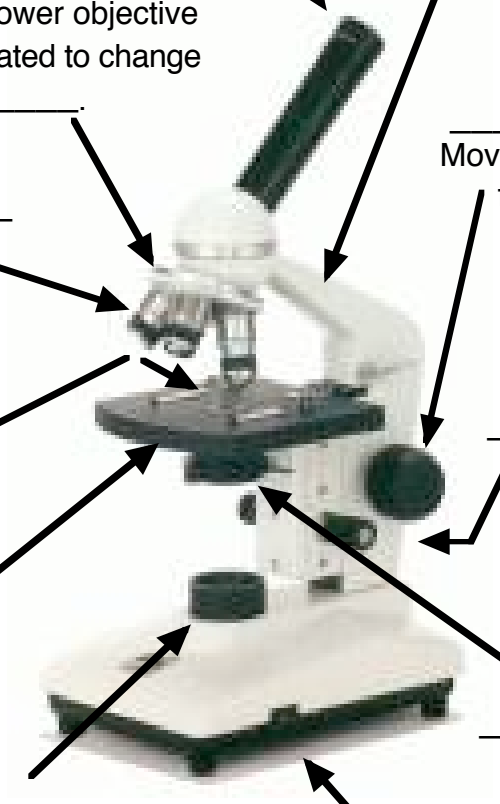

Label each part and complete its description.

A. _____
Contains the _____ lens

B. _____
Holds the ____- and ____- power objective _____; can be rotated to change _____.

C. _____ _____
Magnification ranges from ____ X to ____ X

D. _____ _____ _____ the slide in place

E. _____
Supports the _____ being viewed

F. _____ _____
Projects light _____ through the diaphragm, the _____, and the _____

K. _____
Used to _____ the microscope when carried

J. _____ _____ _____
Moves the stage up and down for _____

I. _____ _____ _____
Moves the stage slightly to _____ the image

H. _____
Regulates the amount of _____ on the specimen

G. _____
Supports the _____

What happens as the power of magnification increases?

Power = ___ x ___ = ___

Power = ___ x ___ = ___

Power = ___ x ___ = ___